Tens and Ones to show 100-120

Chapter 6 - Go Math

Model and Draw

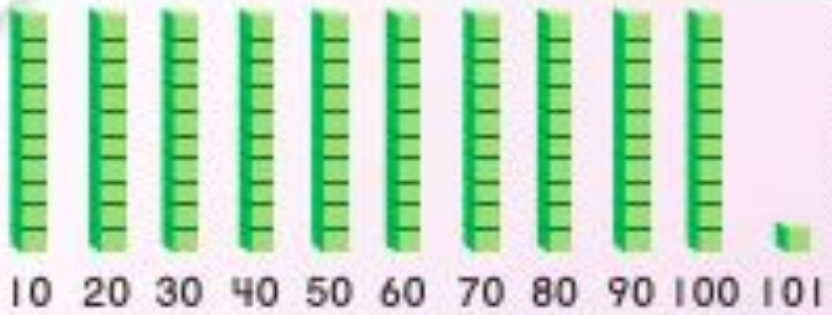

10 tens and 1 more = 101

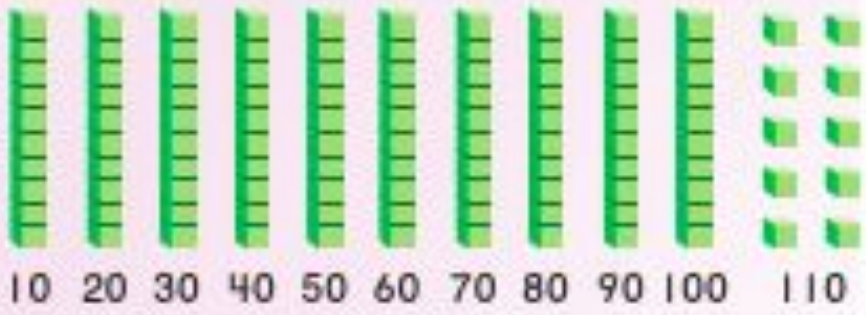

10 tens and 10 more = 110

1.

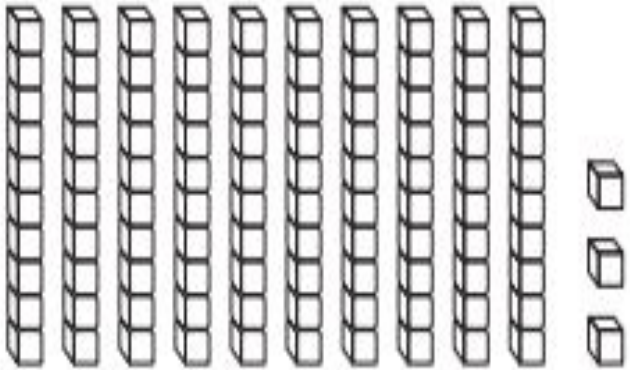

10 tens and 3 more

_____

2.

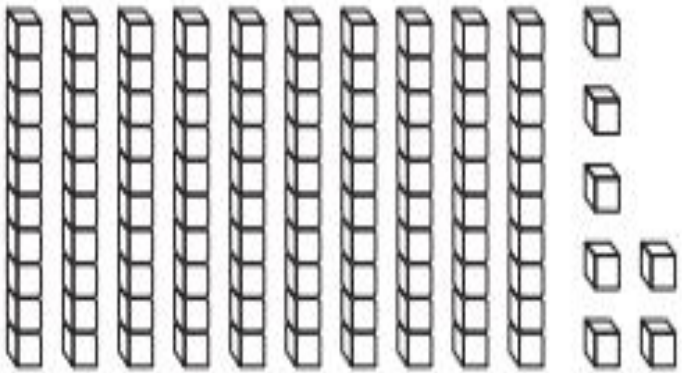

10 tens and 7 more

_____

What is the number?

10 tens and 1 more.

10 tens and 4 more.

The number is _____.

101

11

111

Go Math Lesson 6.9

Practice Pages- 380-382

Model and Draw

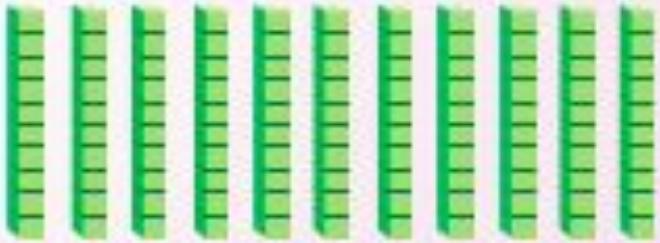

11 tens is 110.

110

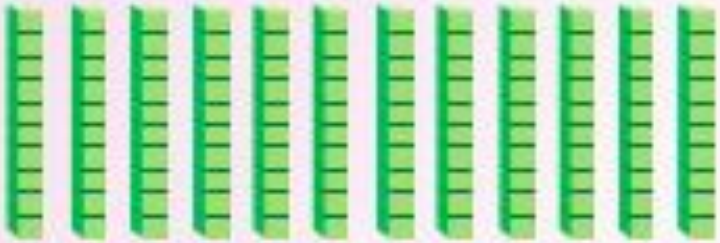

12 tens is 120.

120

3.

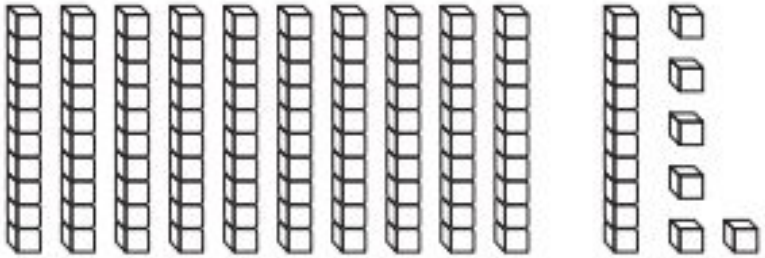

_____

4.

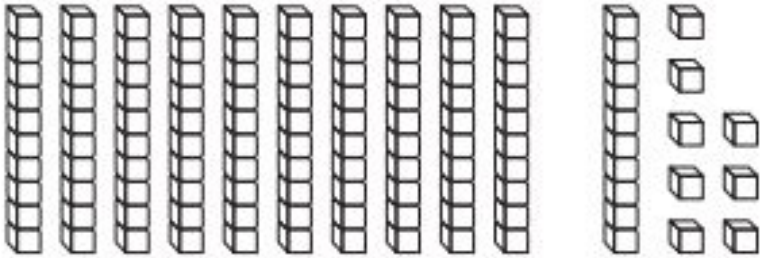

_____

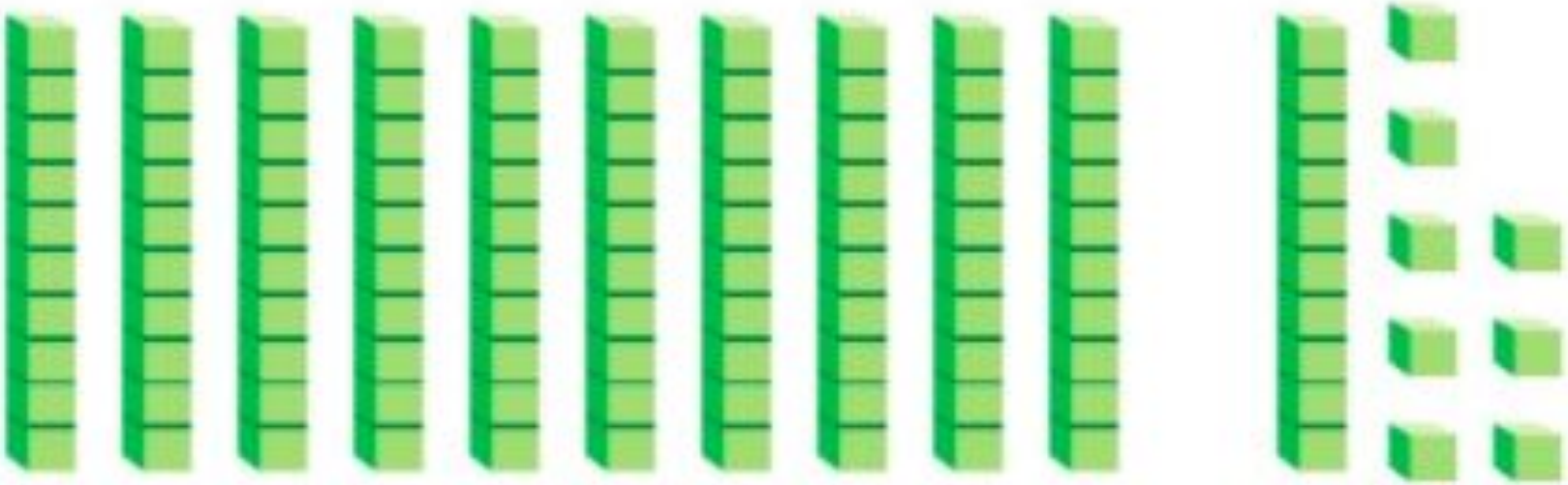

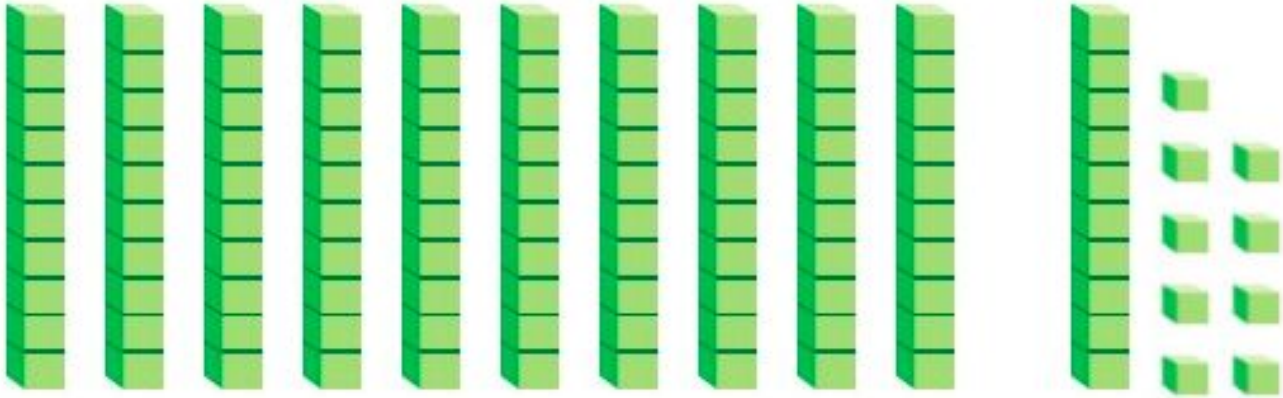

What is the number?

Select the number.

A 99

B 119

C 109

Go Math Lesson 6.10

Practice Pages- 386-388